11+ Non-Verbal Reasoning Examples

Which cube on the right could be produced by the given net?

1.

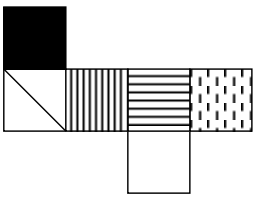

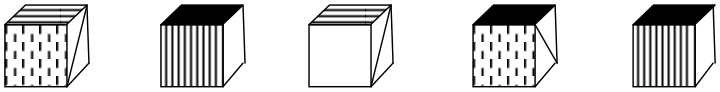

A B C D E

Where is the shape on the left hidden?

2.

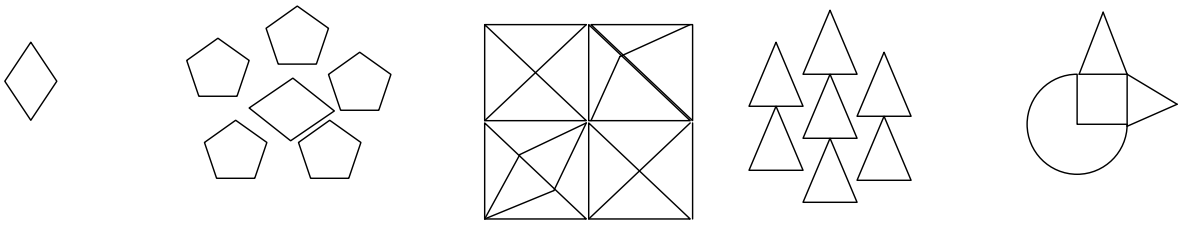

A B C D

Which shape completes the series?

3.

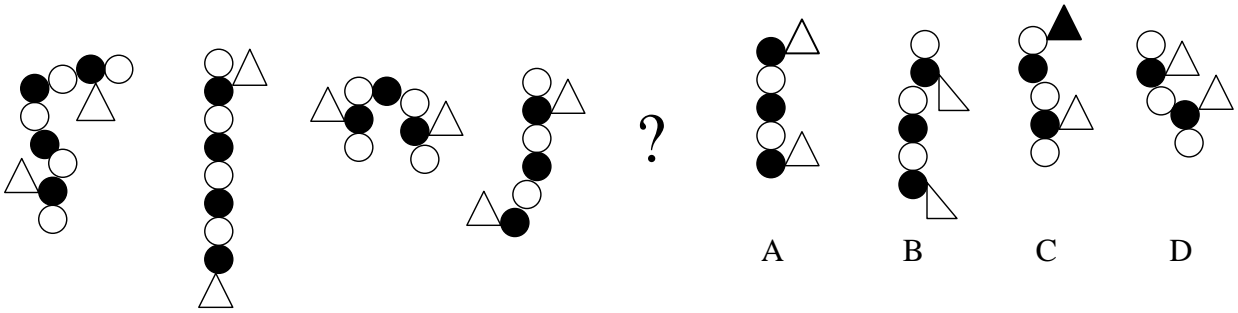

A B C D

Work out the code for the first five shapes, and then write down the code for the final shape.

4.

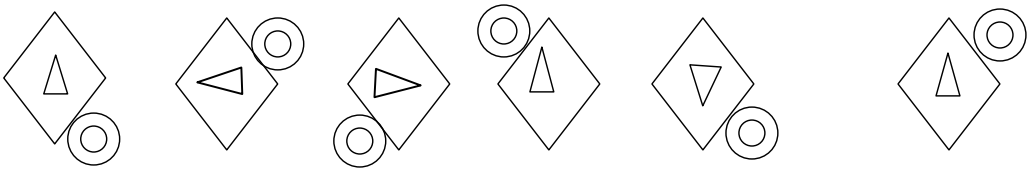

AW BX DZ AY CW ….....?

Which is the odd one out?

5.

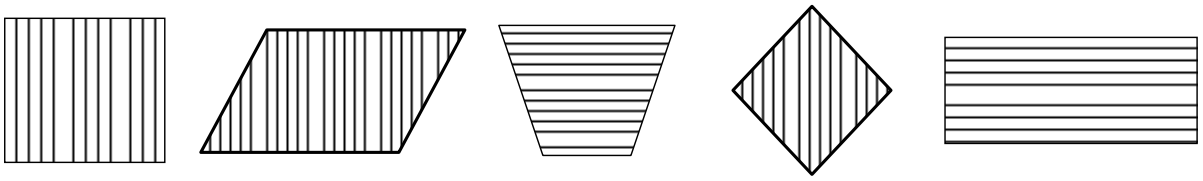

A B C D E

Which shape is the mirror image of the first?

6.

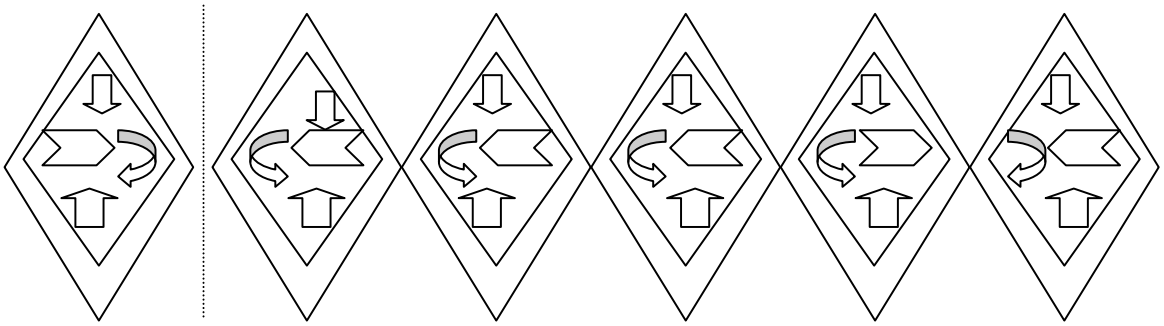

A B C D E

Which shape does not belong with the others?

7.

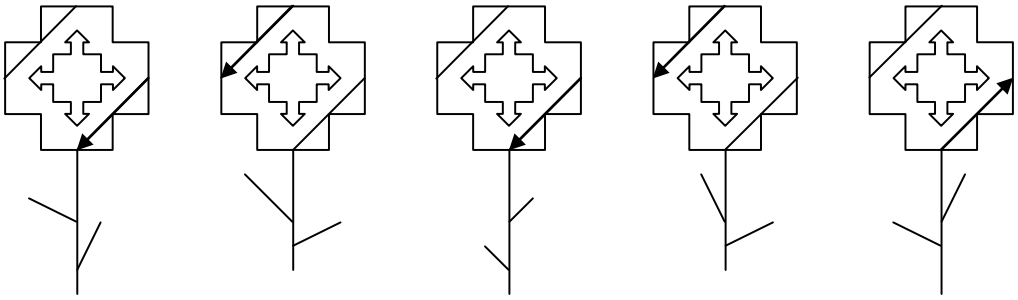

A B C D E

Answers: 1 D 2 A 3 D 4 AX 5 B (no line of symmetry) 6 C 7 E